Elementary Math Worksheet
1st Grade Couting Worksheet
Counting Backwards

NAME _____

Count from 20 to 0 backwards.

20 19 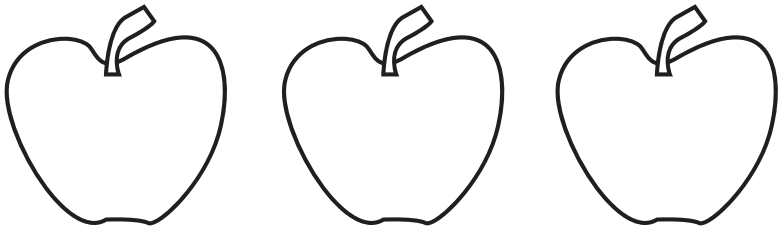 15

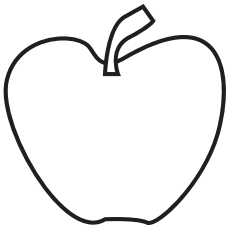 13 12 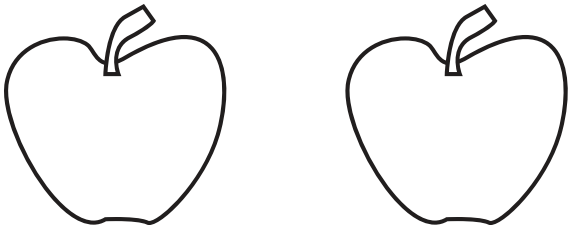

9 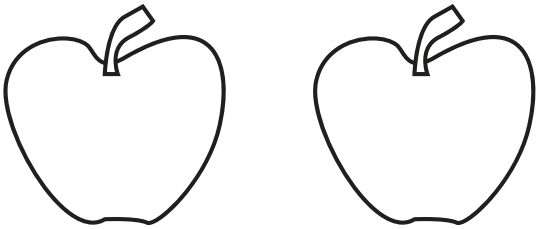 6 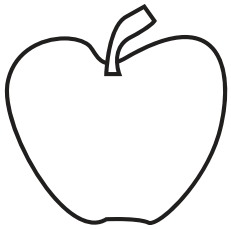

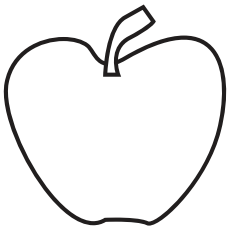 3 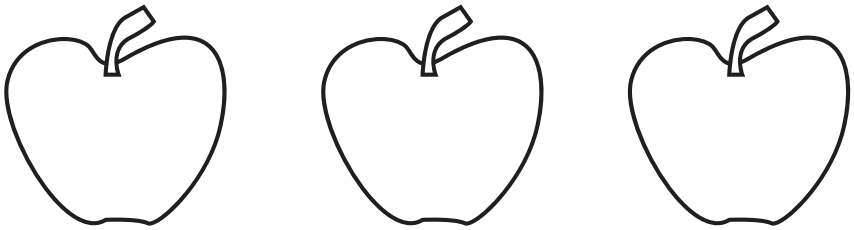